Puzzling Patterns

You need ☑ pattern blocks ☑ a classmate

Activity

Hamish created these designs using pattern blocks: a fish, an animal face, a tree, and a yacht:

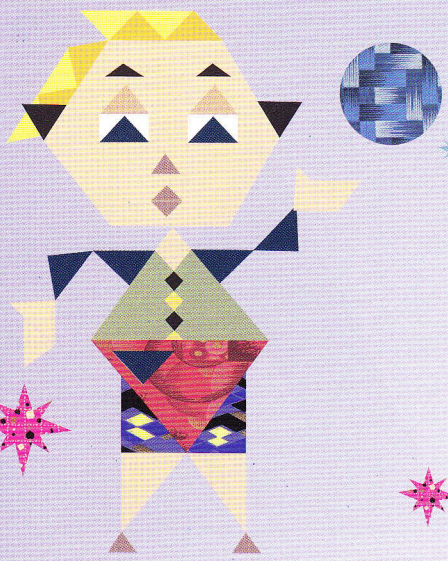

i.

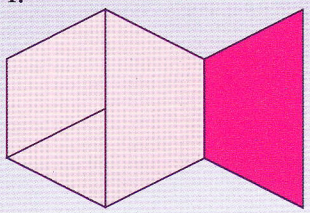

ii.

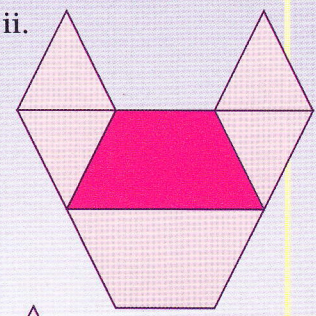

iii.

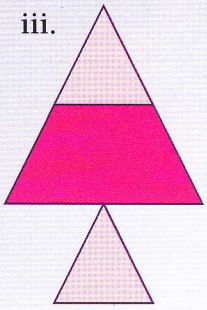

iv.

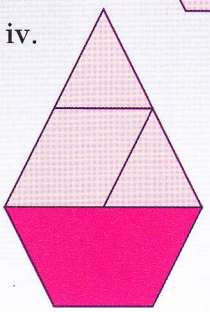

1. What fraction of each design (**i–iv**) is the shaded trapezium?
2. What fraction of each design (**i–iv**) is made using small triangles?
3.

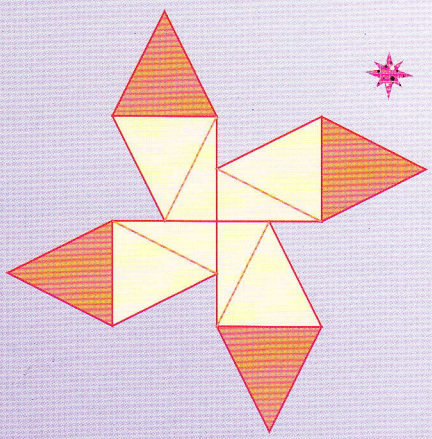

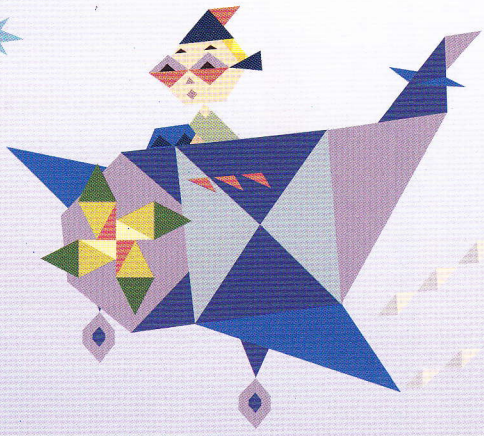

Hamish uses pattern blocks to help him create this windmill design:

   a. What fraction of the design is orange?
   b. What fraction of the design is this shape? ⟶ 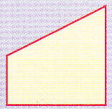
4. Make your own design using pattern blocks, then make up a fraction question for a classmate to solve.